Veggie Plot Puzzle

The squares below show the veggie plots of Sheep, Kid, Lamb, and Goat. Look at each neighbor's sections of beets and carrots. Then answer the questions.

1. Which neighbor's beets take up the most space?

2. Which neighbor planted equal areas of beets and carrots?

1.

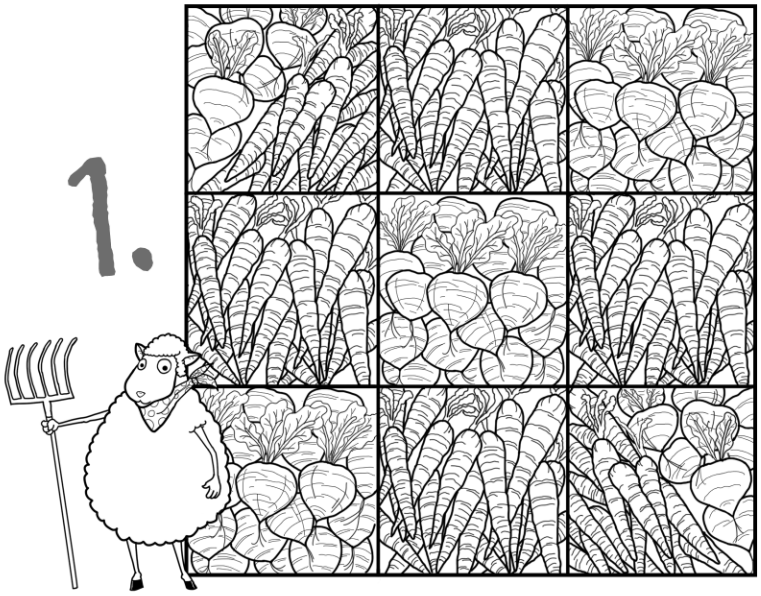

2.

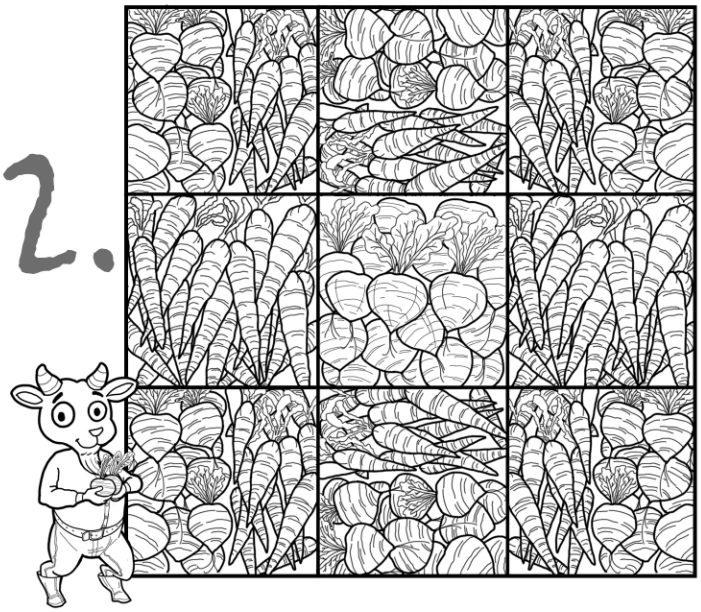

3.

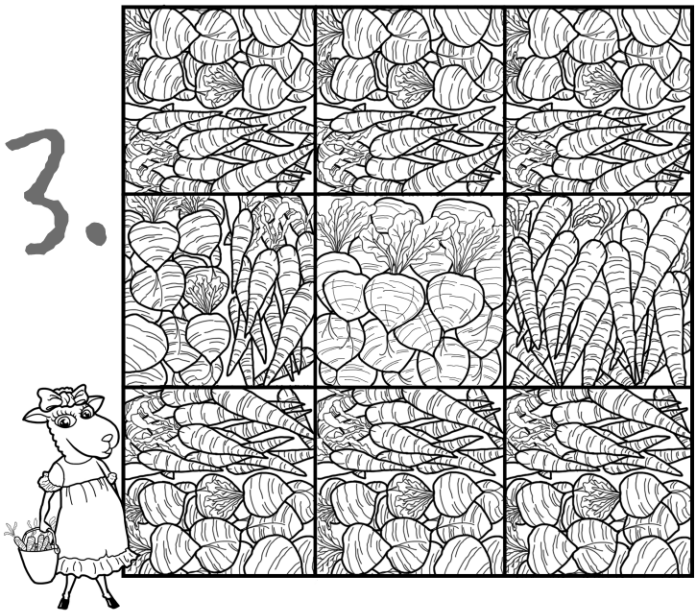

4.

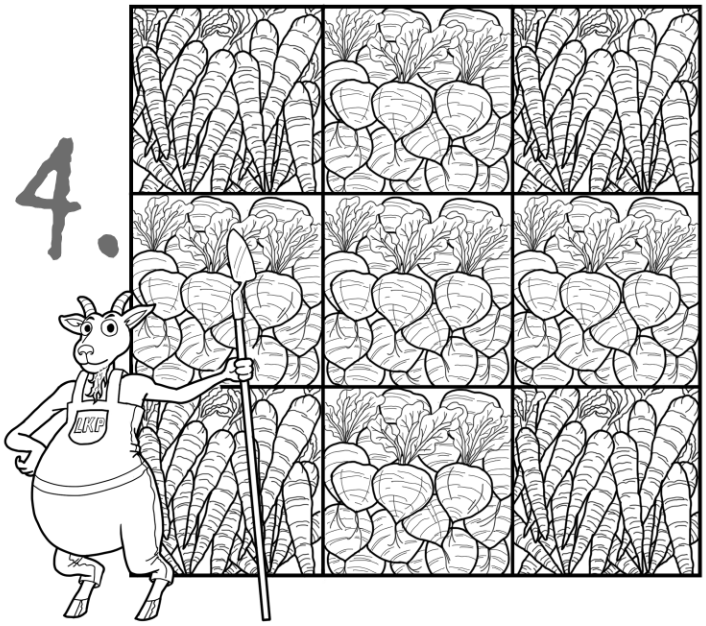

Color the images!